Spider Maths Challenges

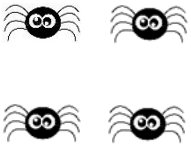

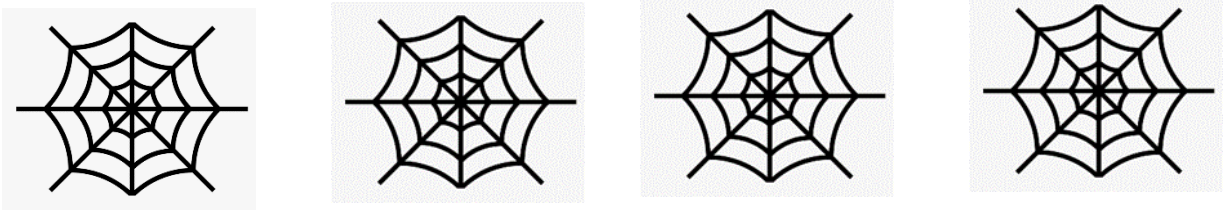

There are 4 Spiders webs and 4 spiders. Can you share them equally between each web?

How many spiders would there be on each web if you had to share 8 spiders?

12 spiders? 16 spiders?

Spider Maths Challenges

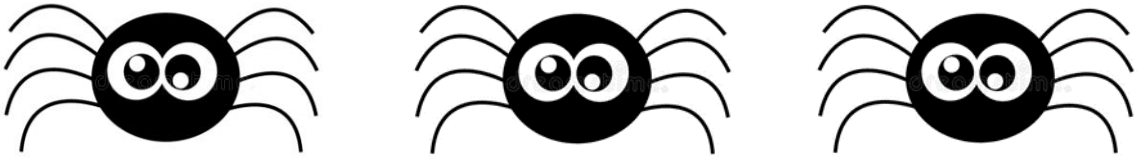

If you had 3 spiders how many eyes would there be altogether?

How many eyes would there be in total if you had 5 spiders? 8 spiders? 10 spiders?

Spider Maths Challenges

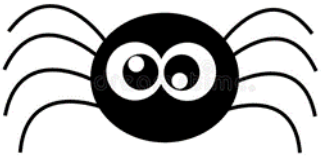

Your spider is in a football team and needs football boots. How many boots would she need?

How many boots would 2 spiders need? What about 3 spiders?